Name

1 How many more to make **10**?

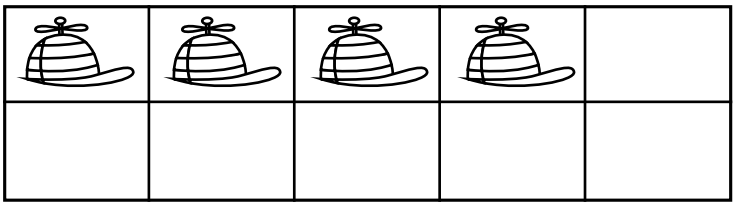

more

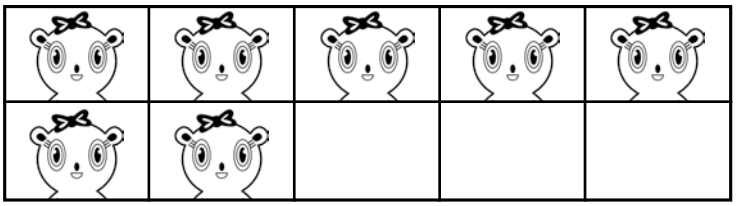

more

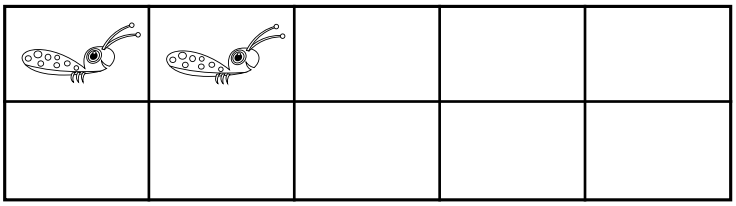

more

2 Fill in the number sentence.

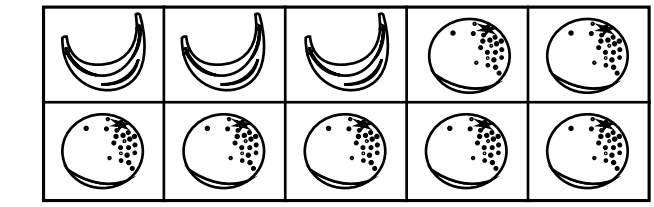

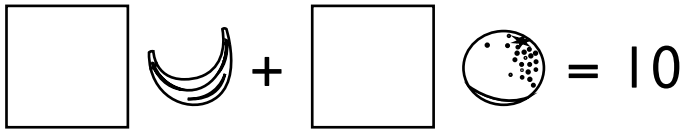

= 10

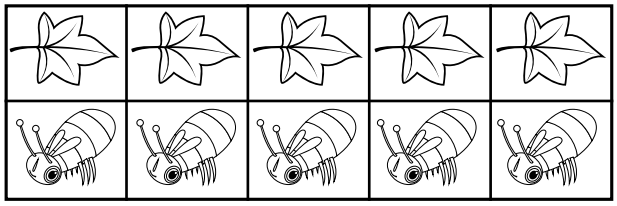

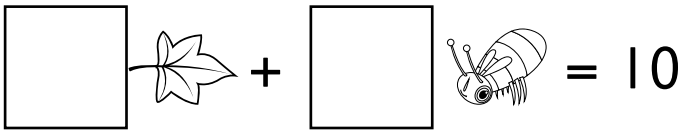

= 10

Copyright © Mathseeds and Blake eLearning 2015

Add to 10 part 2

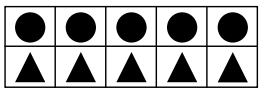

Lesson 36 • Worksheet 2 **Addition**

Name

Write the number pairs that add to **10**.

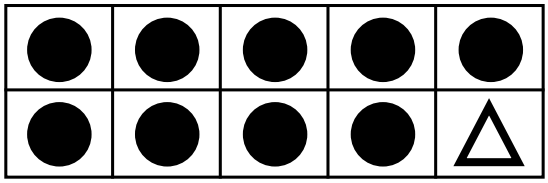

☐ + ☐ = 10

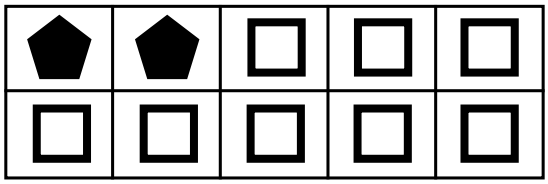

☐ + ☐ = 10

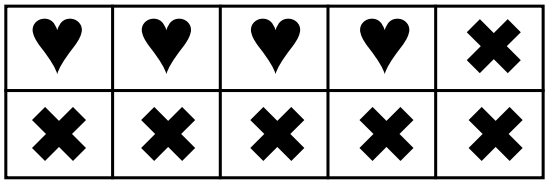

☐ + ☐ = 10

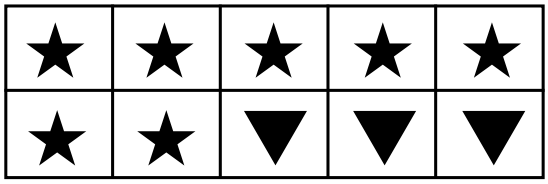

☐ + ☐ = 10

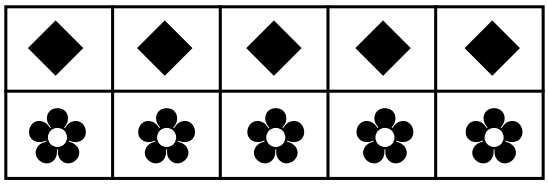

☐ + ☐ = 10

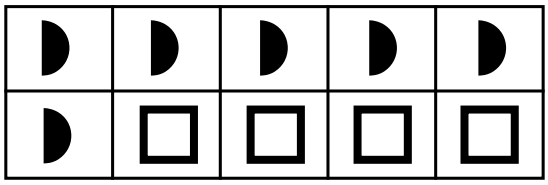

☐ + ☐ = 10

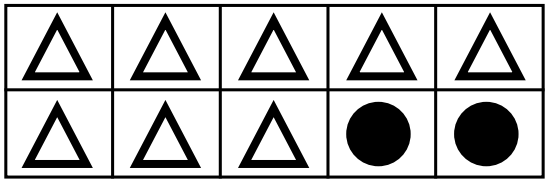

☐ + ☐ = 10

Copyright © Mathseeds and Blake eLearning 2015

Name

1

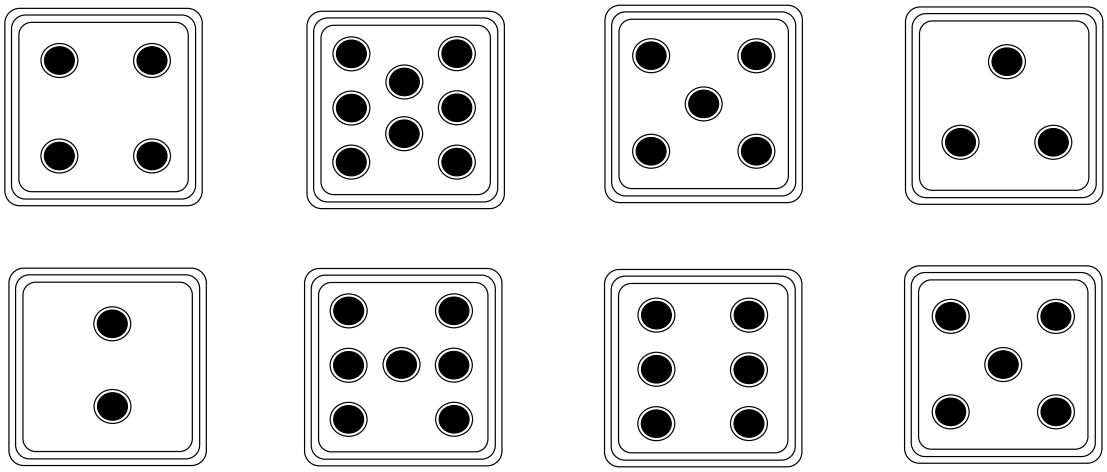

Join the pairs that make **10**.

2

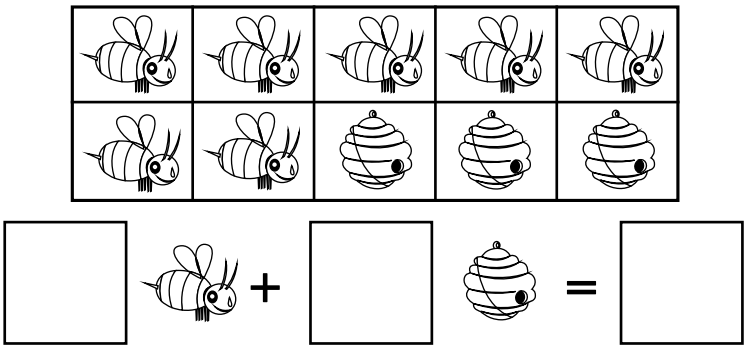

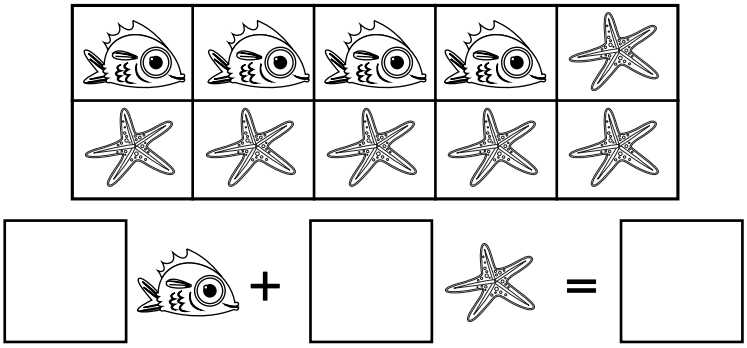

Count to find the total.

Copyright © Mathseeds and Blake eLearning 2015

Add to 10 part 2

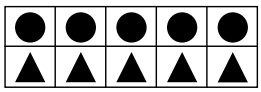

Lesson 36 • Worksheet 4 Check

Name

1 Make 10 and complete the sum.

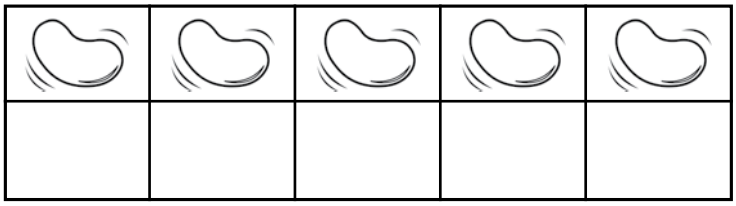

5 + ☐ = ☐

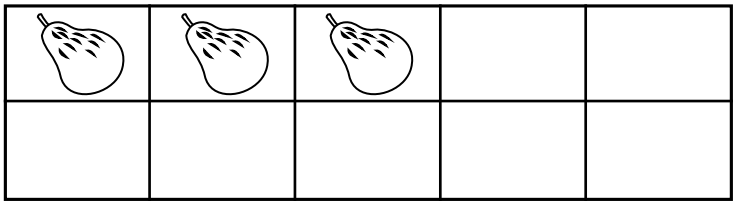

3 + ☐ = ☐

2

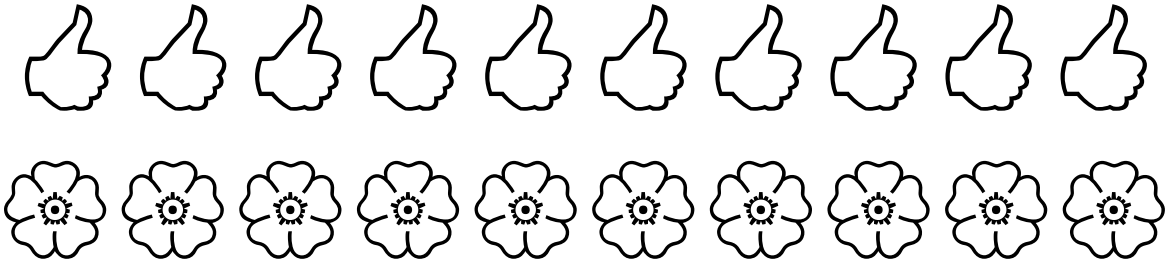

Use colour to show 2 different ways to make 10.

3

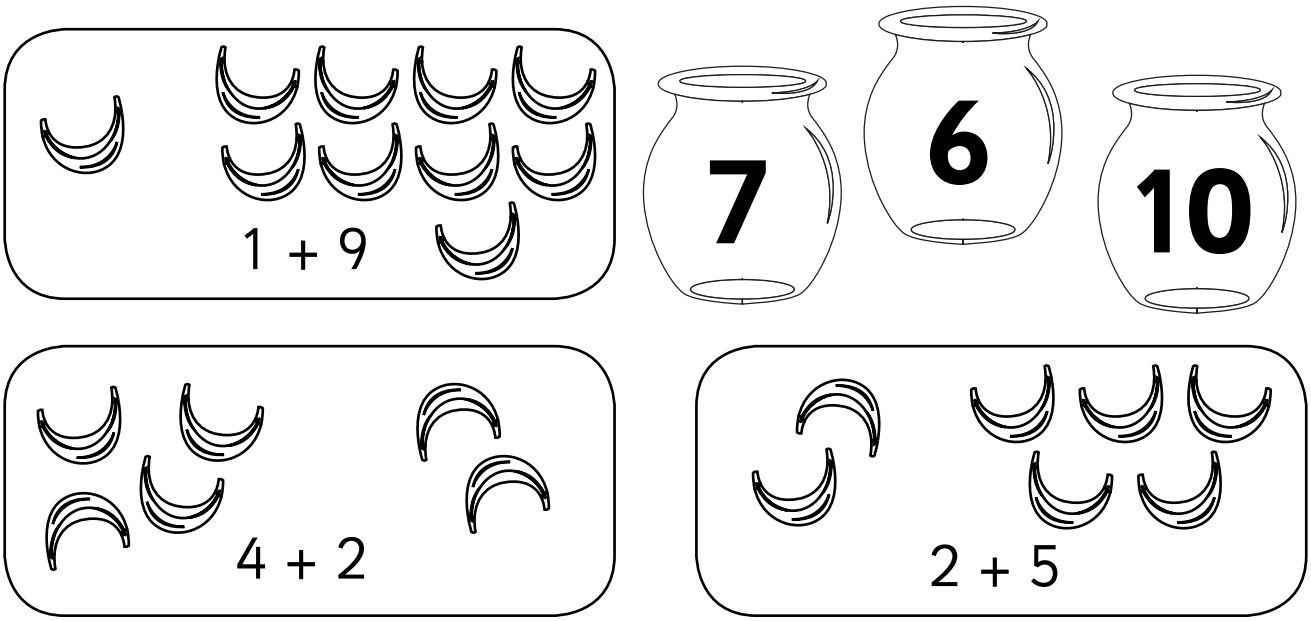

Join Mango's sums to the answers.

Copyright © Mathseeds and Blake eLearning 2015