Add to 10

Name

1

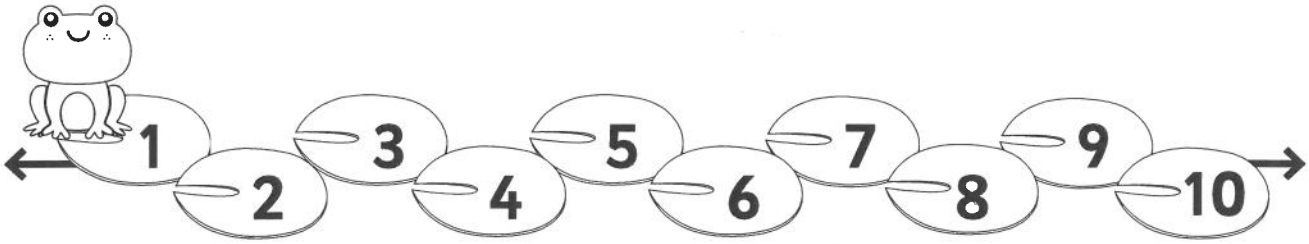

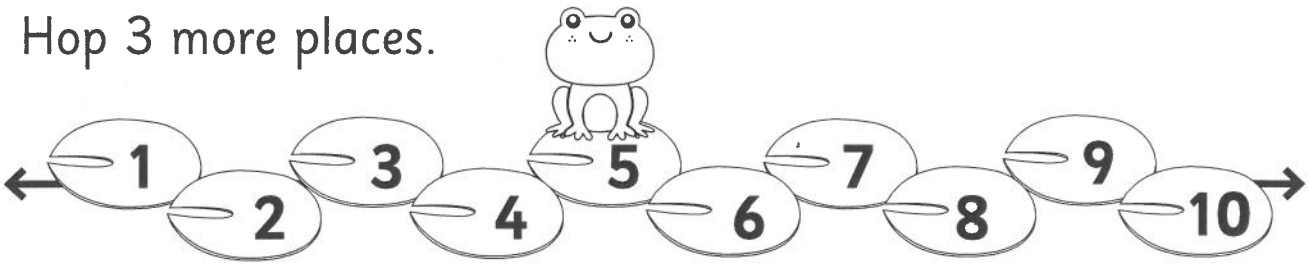

Hop 4 more places.

$1 + 4 = \square$

Hop 3 more places.

$5 + 3 = \square$

2 Find the answers.

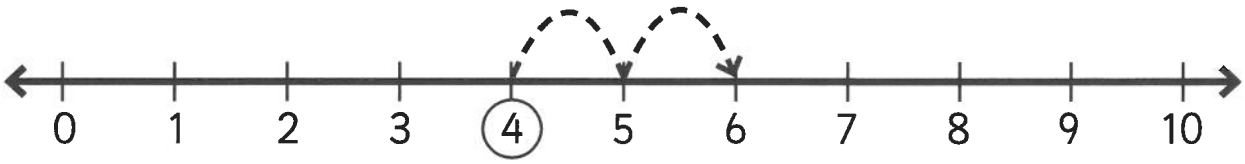

$4 + 2 = \square$

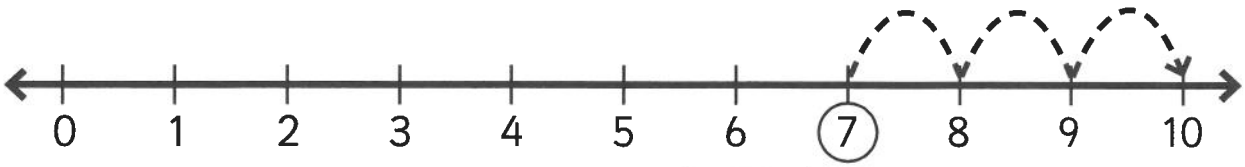

$7 + 3 = \square$

Copyright © Mathseeds and Blake eLearning 2015