Name

1 Find the missing numbers.

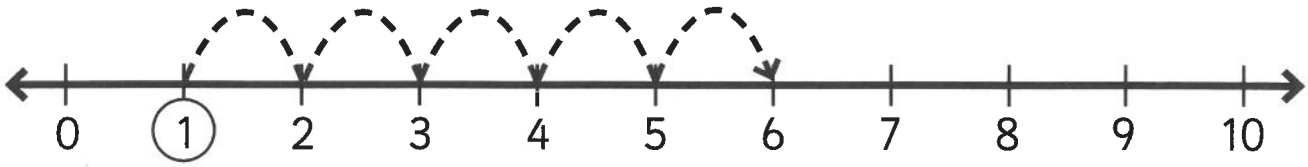

$\square + 5 = 6$

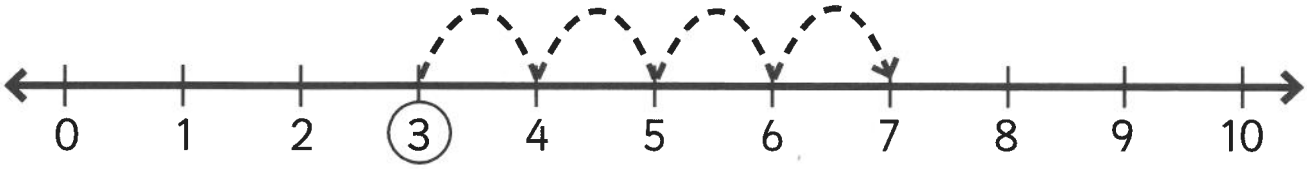

$3 + \square = 7$

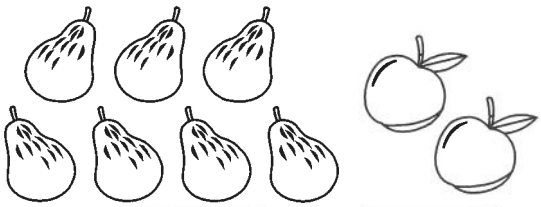

$7 + \square = \square$

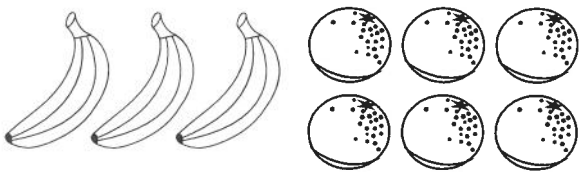

$\square + 6 = \square$

Copyright © Mathseeds and Blake eLearning 2015