


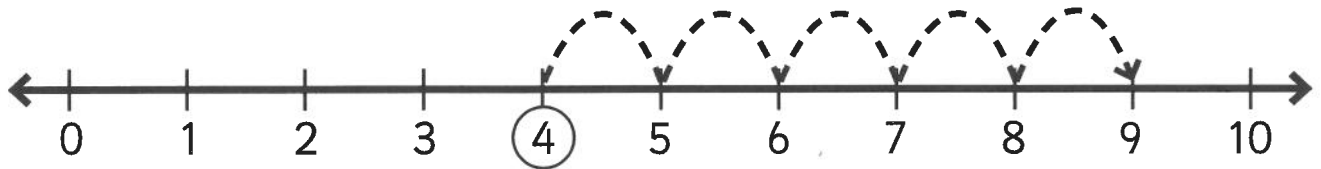
## Add to 10

Name \_\_\_\_\_

1 Fill in the number sentence.



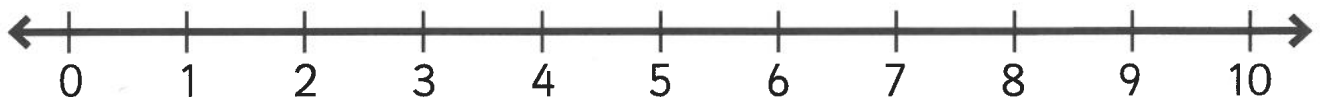
$$\square + \square = \square$$



$$\square + \square = \square$$

2 Show the sum on the number line.

$$2 + 3 = \square$$



$$4 + 4 = \square$$

